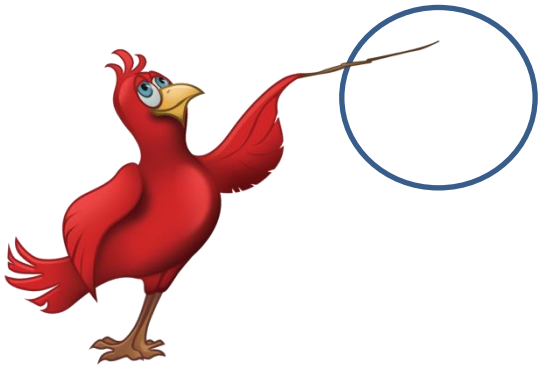

ROUND AND ROUND WE GO!!

Round the following numbers to the nearest ten and write them in the circle below.

913 **53** **777** **22**

Now write the sum of the numbers in the four circles: _____

Round the following numbers to the nearest ten and write them in the circle below.

12 **633** **81** **891**

Now write the sum of the numbers in the four circles: _____

Round the following numbers to the nearest ten and write them in the circle below.

247 **998** **1616** **478**

Now write the sum of the numbers in the four circles: _____